NAME:

Math PATHWAYS & PITFALLS

Math Words

two
2

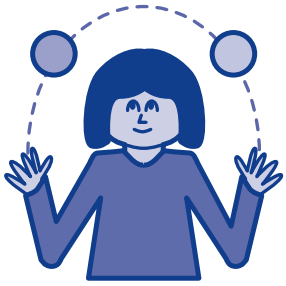

three
3

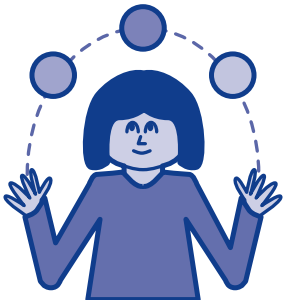

four
4

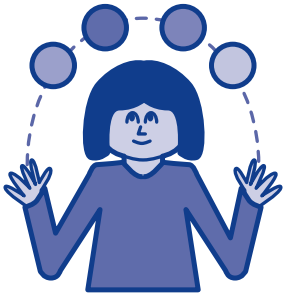

© WestEd. All rights reserved.

NAME:

Starter Problem

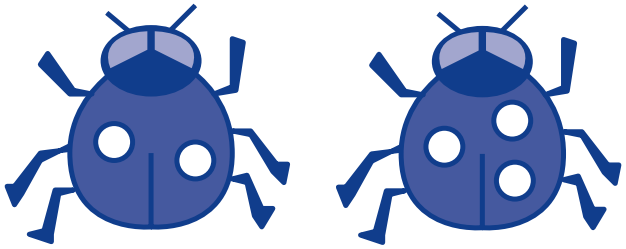

Circle the ladybug that has 3 dots.

Student Thinking

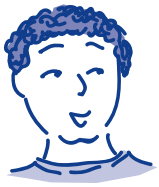

Amar

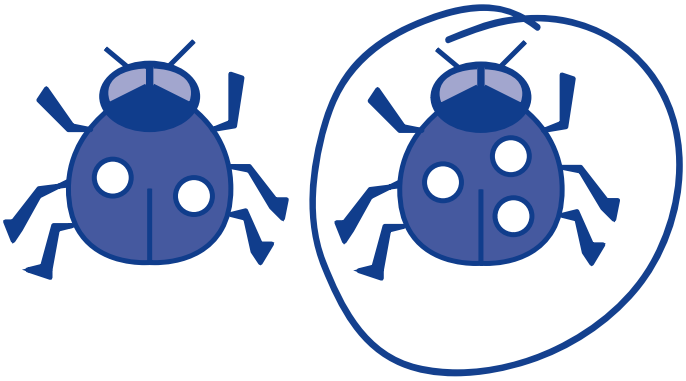

I could tell by looking that the first ladybug has only 2 dots. The other ladybug has 3 dots. I counted to check.

© WestEd. All rights reserved.

NAME:

Our Turn

Circle the ladybug that has 3 dots.

1.

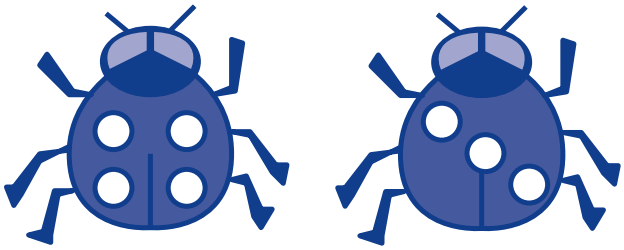

2.

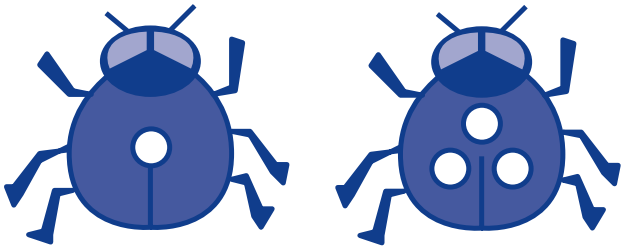

3.

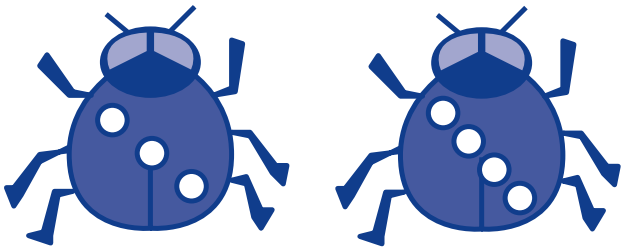

© WestEd. All rights reserved.

NAME:

Mini Lesson

Circle the ladybug that has 4 dots.

1.

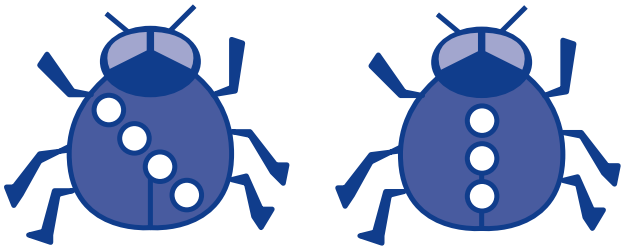

2.

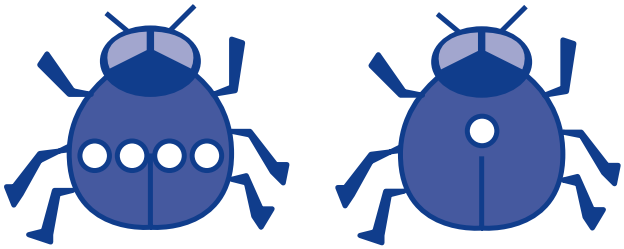

3.

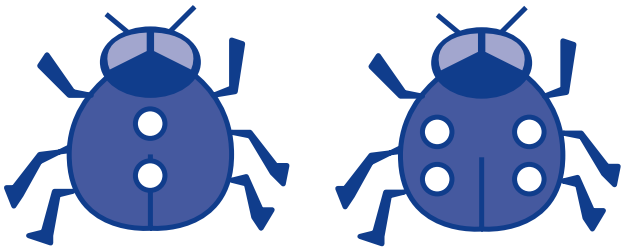

© WestEd. All rights reserved.